Check us out on the web at: www.4aceproductions.com

Brian Richards Presents

Optical Illusions

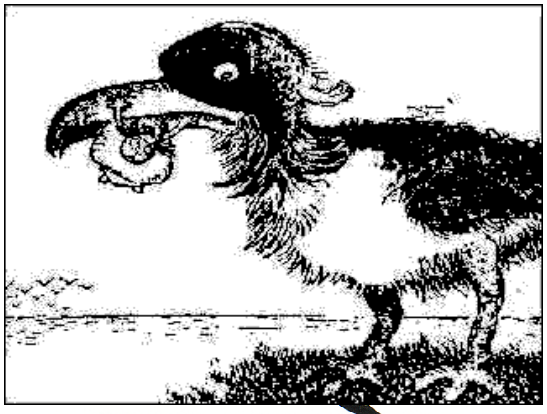

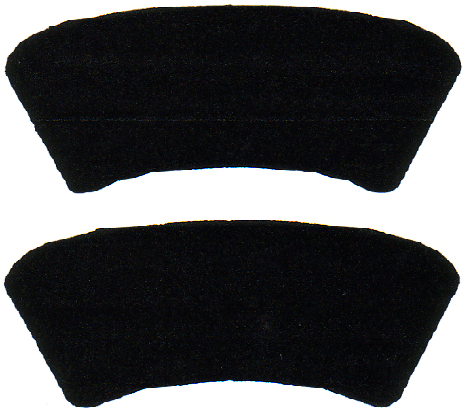

Do you see a bird or a man in a boat fishing?
To see the man turn the picture over!

Q: Which boomerang is bigger?
A: They both are the same size.

Q: Which rabbit is bigger?
A: They both are the same size.

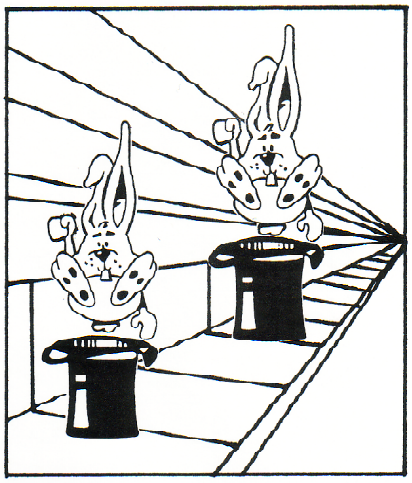

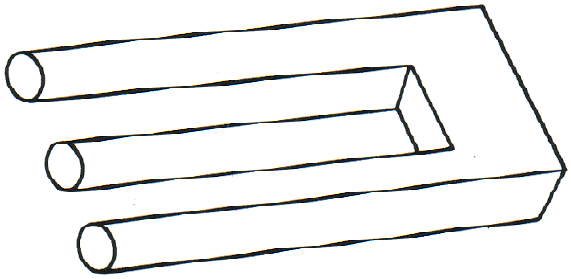

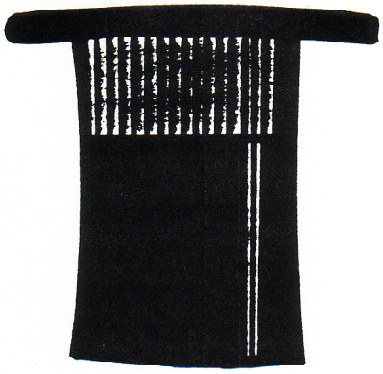

Q: Which is longer - The brim of the hat or its sides?

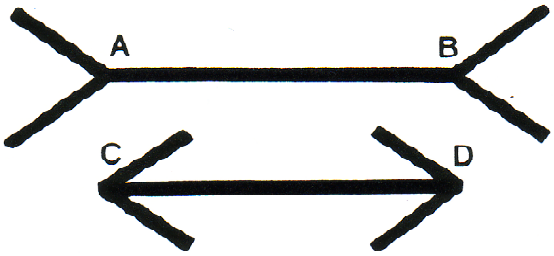

Which of these lines is longer—line AB or line CD?

Q: Which of these lines is longer - line AB or line CD?